Name:_____

2D SHAPES

Drawing	Shape Name	# Edges	# vertices

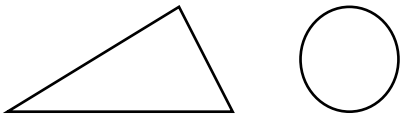

Which shape has more sides?

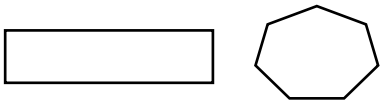

Which shape has less vertices?

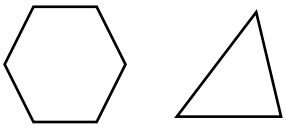

Which shape has less sides?

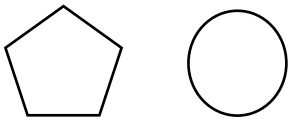

Which shape has straight sides?

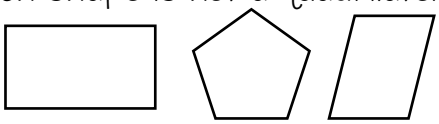

Which shape is not a quadrilateral?

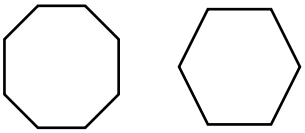

Which shape has more vertices?

Name _____

B

2D shapes

Write the name of each shape.

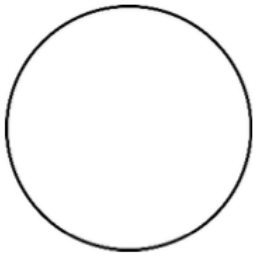

_____

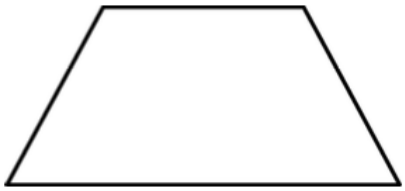

_____

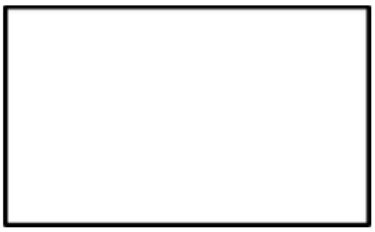

_____

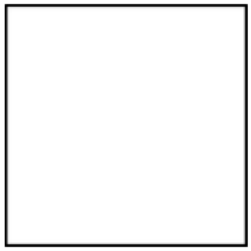

_____

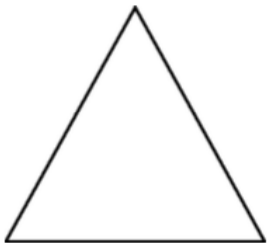

_____

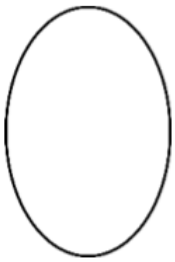

_____

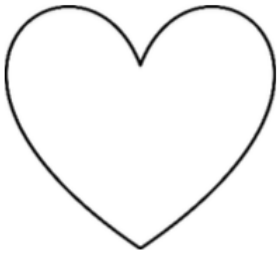

_____

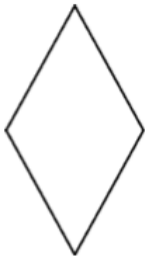

_____

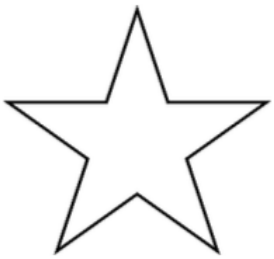

_____

Word Bank

triangle	star	oval
heart	trapezoid	rhombus
rectangle	square	circle

© Miss Giraffe