Name: _____ Date: _____

Comparing 2-D Shapes

Draw or label each shape and write how many edges and vertices it has in the table below. Remember: vertices are corners.

Shape	Name	Number of Edges	Number of Vertices
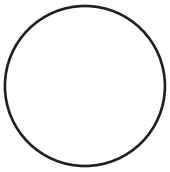			
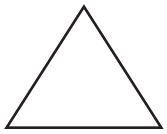	Triangle	3	3
	Square		
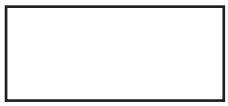			
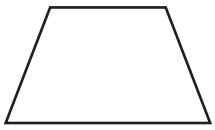			
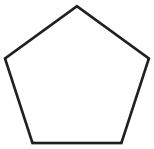			
	Hexagon		

education.com

Copyright © 2018 Education.com LLC All Rights Reserved
More worksheets at www.education.com/worksheets

Name _____

B

2D shapes

Write the name of each shape.

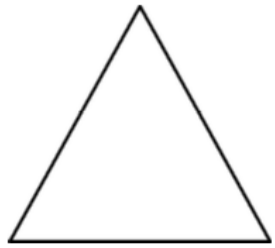

_____

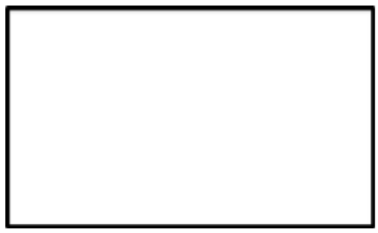

_____

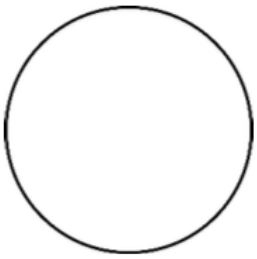

_____

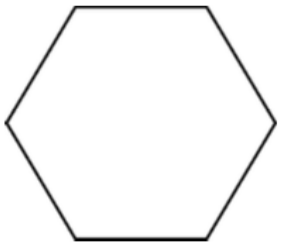

_____

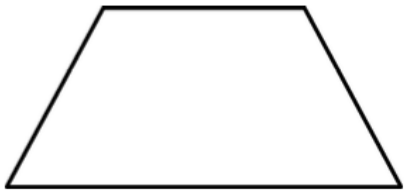

_____

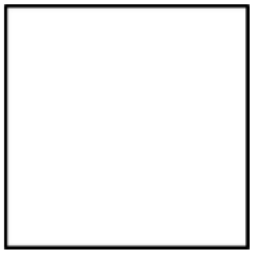

_____

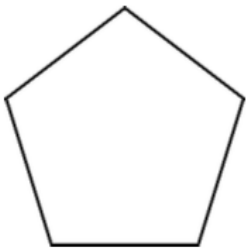

_____

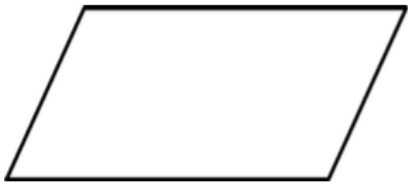

_____

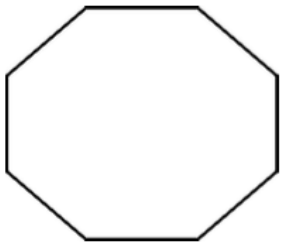

_____

Word Bank

square	circle	triangle
octagon	parallelogram	pentagon
trapezoid	rectangle	hexagon

© Miss Giraffe