Name _____

B

# 2D shapes

© Miss Giraffe

Write what shape each real life object is.

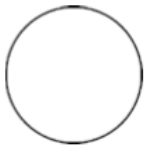
circle

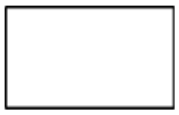
rectangle

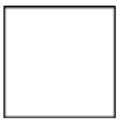
square

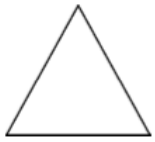
triangle

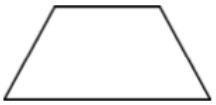
trapezoid

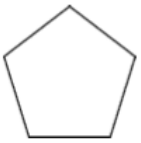
pentagon

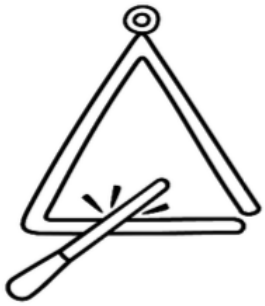

_____

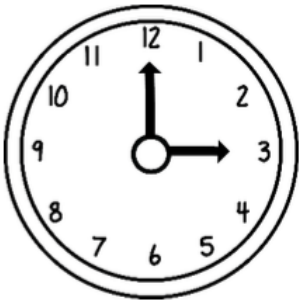


_____

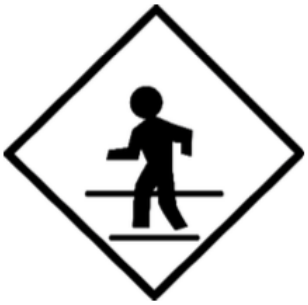

_____

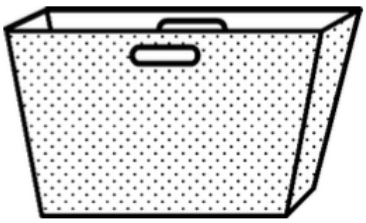

_____

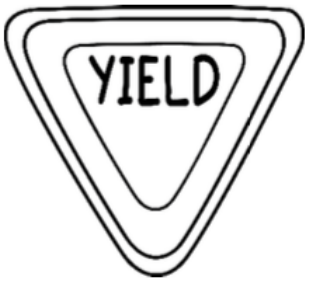


_____

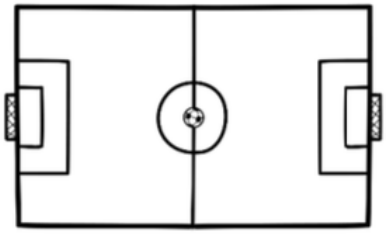

_____

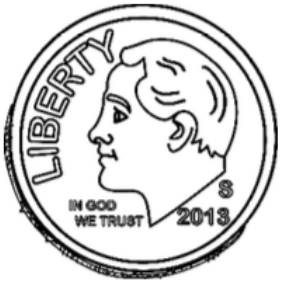


_____

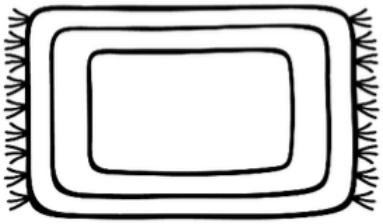

_____

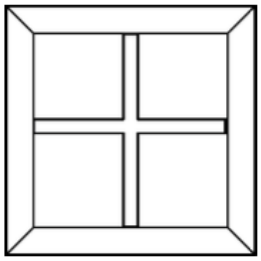

_____

Name _____

B

# 3D shapes

© Miss Giraffe

Write what shape each real life object is.

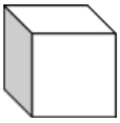
cube

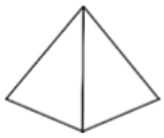
pyramid

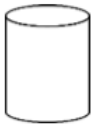
cylinder

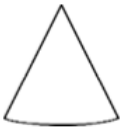
cone

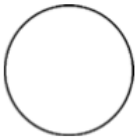
sphere

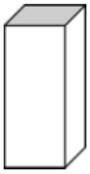
rectangular prism

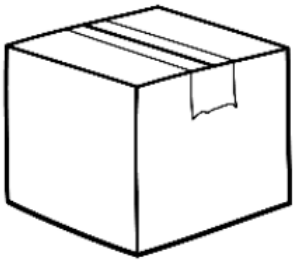

_____

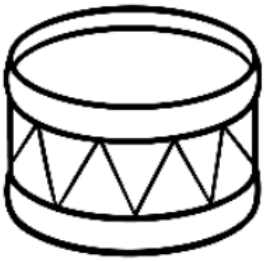

_____

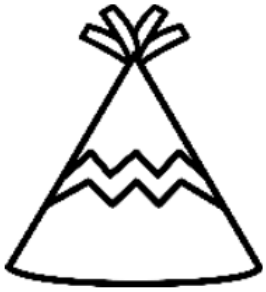

_____

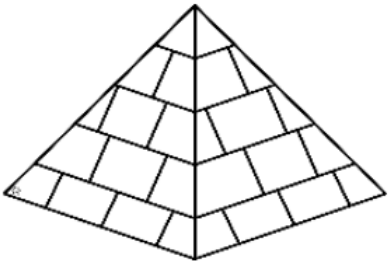

_____

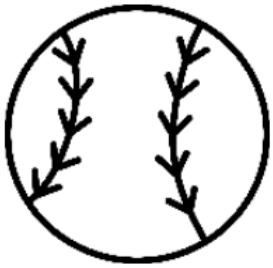

_____

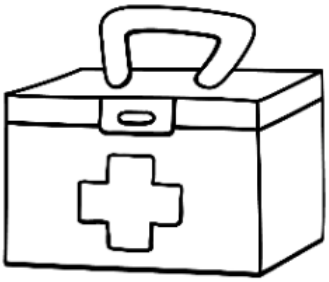

_____

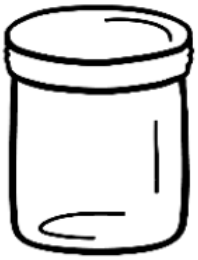

_____

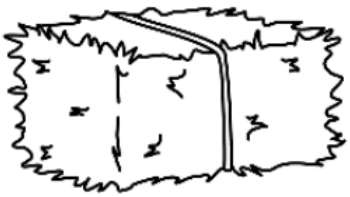

_____

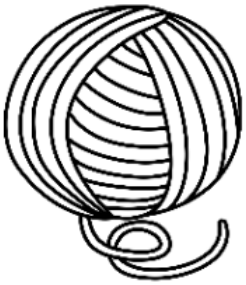

_____